Counting Crayons

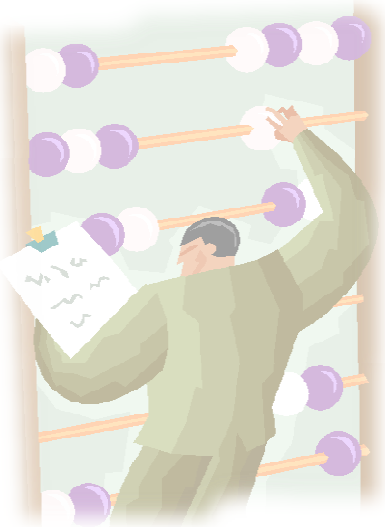

Count in 2's.

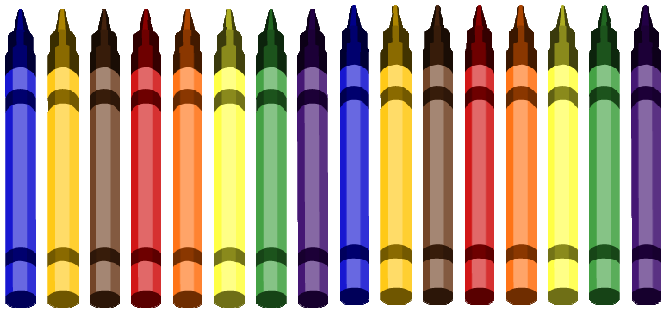

How many crayons? ☐

How many groups of 2? ☐

Count in 5's

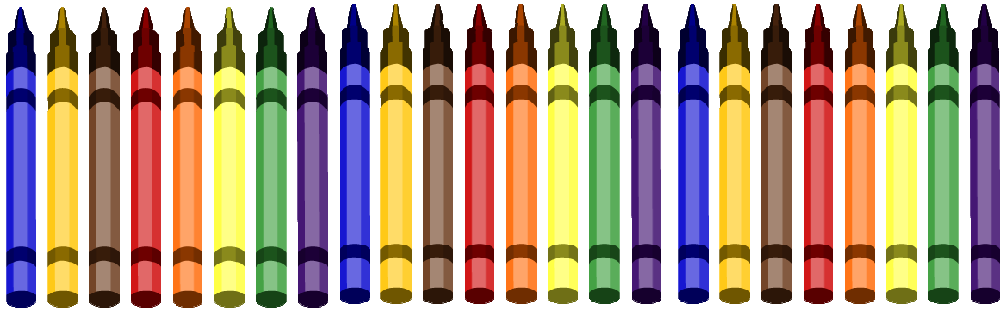

How many crayons? ☐

How many groups of 5? ☐

Count in 10's

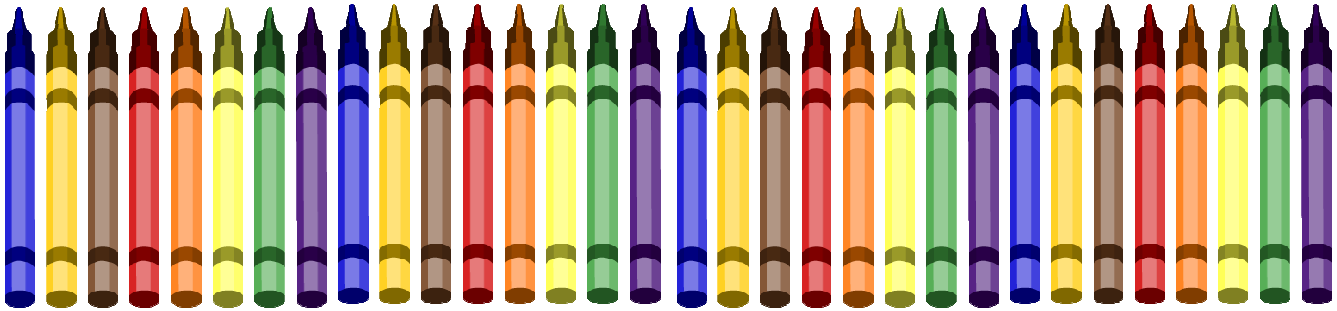

How many crayons? ☐

How many groups of 10? ☐

©2009 www.eslsouthkorea.net